EXCELONZ
PRACTICE TO EXCEL

Class:Class 8 Subject: Maths Topic:Circle

S.No	Question	Answer Options	
1	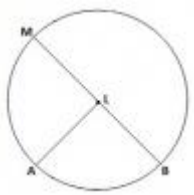 In the given image, identify the diameter.	LB LM AL MB	☐ ☐ ☐ ☐
2	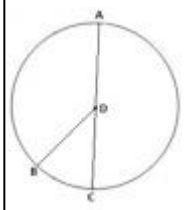 In the given image, identify the diameter.	DB AC AD AB	☐ ☐ ☐ ☐
3	Solve the question : Find the length of the chord of a circle with radius 10 cm and which is at a distance of 6 cm from the centre _____ m	Answer _____	

© 2015 Learning World Education Solutions Pvt. Ltd (LWES). Excelonz is a brand of LWES. All Rights Reserved. This content may not be used, altered, copied,re-used or redistributed without prior consent from LWES.

4	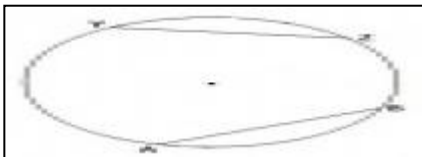 Identify the chord in the given image.	YZ and AB YA and ZB	☐ ☐
5	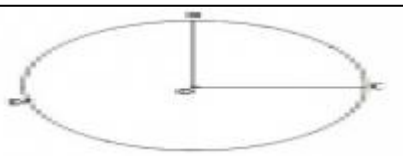 Identify the major arc in the given image.	CBD BCD	☐ ☐

© 2015 Learning World Education Solutions Pvt. Ltd (LWES). Excelonz is a brand of LWES. All Rights Reserved. This content may not be used, altered, copied,re-used or redistributed without prior consent from LWES.

Correct Answer is
1. Correct Ans option is MB
2. Correct Ans option is AC
3. Correct Answer is 16
4. Correct Ans option is YZ and AB
5. Correct Ans option is BCD

© 2015 Learning World Education Solutions Pvt. Ltd (LWES). Excelonz is a brand of LWES. All Rights Reserved. This content may not be used, altered, copied,re-used or redistributed without prior consent from LWES.