EXCELONZ
PRACTICE TO EXCEL

Class:Class 6 Subject: Maths Topic:Geometry

S.No	Question	Answer Options	
1	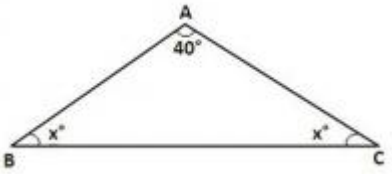 Choose the correct option : In the given image, the value of x in the triangle ABC is	40° 50° 60° 70°	☐ ☐ ☐ ☐
2	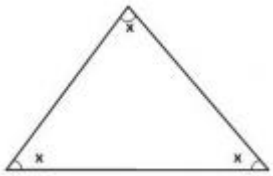 Choose the correct option : In the given figure the value of x is	30 degree 70 degree 50 degree 60 degree	☐ ☐ ☐ ☐

© 2015 Learning World Education Solutions Pvt. Ltd (LWES). Excelonz is a brand of LWES. All Rights Reserved. This content may not be used, altered, copied,re-used or redistributed without prior consent from LWES.

3	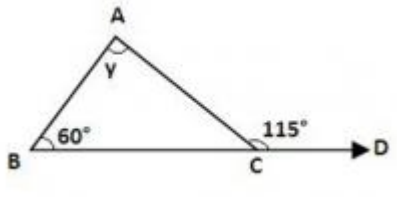 Choose the correct option : The value of y in the given figure is	60° 55° 120° 75°	☐ ☐ ☐ ☐
4	Fill in the blanks : A triangle which has no 2 sides equal in length is known as _____ triangle.	Answer _____	
5	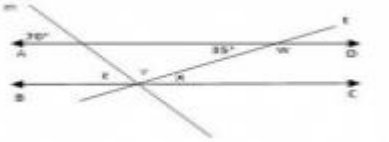 State whether this is true or false : In the given figure AB is parallel to CD and 't' and 'm' are transversal. The value of y = 35 degree	True False	☐ ☐

© 2015 Learning World Education Solutions Pvt. Ltd (LWES). Excelonz is a brand of LWES. All Rights Reserved. This content may not be used, altered, copied,re-used or redistributed without prior consent from LWES.

Correct Answer is
1. Correct Ans option is 70°
2. Correct Ans option is 60 degree
3. Correct Ans option is 55°
4. Correct Answer is scalene
5. Correct Ans option is False

© 2015 Learning World Education Solutions Pvt. Ltd (LWES). Excelonz is a brand of LWES. All Rights Reserved. This content may not be used, altered, copied,re-used or redistributed without prior consent from LWES.