EXCELONZ
PRACTICE TO EXCEL

Class:Class 2 Subject: Maths Topic:Time

S.No	Question	Answer Options	
1	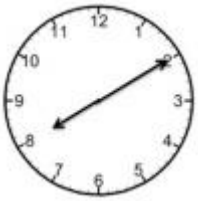 Read the clock and select the time.	8:02 8:10 7:10 8:40	
2	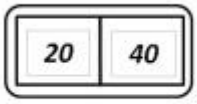 Read the digital clock and select the correct time	8:40 AM 8:40 PM 2:40 PM 2:40 AM	

© 2015 Learning World Education Solutions Pvt. Ltd (LWES). Excelonz is a brand of LWES. All Rights Reserved. This content may not be used, altered, copied,re-used or redistributed without prior consent from LWES.

3	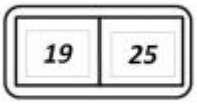 Read the digital clock and select the correct time	9:25 PM 9:25 AM 7:25 AM 7:25 PM	☐ ☐ ☐ ☐
4	Fill in the blank looking at the clock : _____ past 6	Answer _____	
5	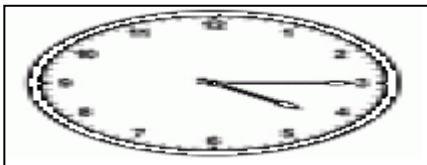 Based on the image, state true or false : The time as per the clock face is Quarter Past 4.	True False	☐ ☐

© 2015 Learning World Education Solutions Pvt. Ltd (LWES). Excelonz is a brand of LWES. All Rights Reserved. This content may not be used, altered, copied,re-used or redistributed without prior consent from LWES.

Correct Answer is
1. Correct Ans option is 8:10
2. Correct Ans option is 8:40 PM
3. Correct Ans option is 7:25 PM
4. Correct Answer is Quarter
5. Correct Ans option is True

© 2015 Learning World Education Solutions Pvt. Ltd (LWES). Excelonz is a brand of LWES. All Rights Reserved. This content may not be used, altered, copied,re-used or redistributed without prior consent from LWES.