EXCELONZ
PRACTICE TO EXCEL

Class:Class 1 Subject: Maths Topic:Patterns

S.No	Question	Answer Options
1	In the images given, which series is incorrect ?	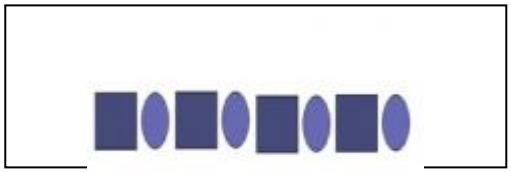 ☐ 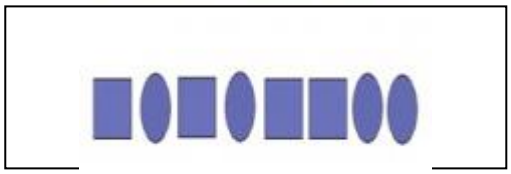 ☐ 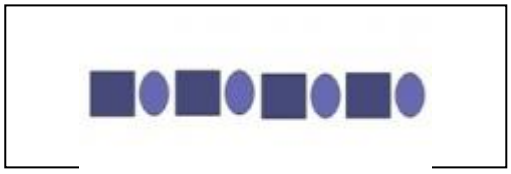 ☐ 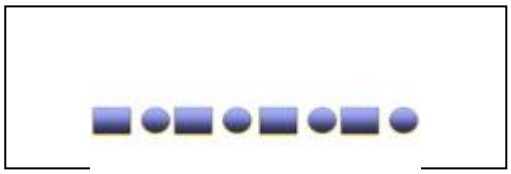 ☐
2	Find the missing number in the patterns : 19, 17, 15, 13, 11, 9, _____ , 5, 3	Answer _____
3	Complete the series : 3, 6, 9, 12, _____	Answer _____
4	Complete the series : 4, 8, 12, 16, _____	Answer _____

© 2015 Learning World Education Solutions Pvt. Ltd (LWES). Excelonz is a brand of LWES. All Rights Reserved. This content may not be used, altered, copied,re-used or redistributed without prior consent from LWES.

5	Write the numbers that come next : 3, 6, 9, 12, 15, _____	Answer _____

© 2015 Learning World Education Solutions Pvt. Ltd (LWES). Excelonz is a brand of LWES. All Rights Reserved. This content may not be used, altered, copied,re-used or redistributed without prior consent from LWES.

Correct Answer is
1.

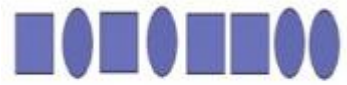

Correct Ans Image is

2. Correct Answer is 7
3. Correct Answer is 15
4. Correct Answer is 20
5. Correct Answer is 18

© 2015 Learning World Education Solutions Pvt. Ltd (LWES). Excelonz is a brand of LWES. All Rights Reserved. This content may not be used, altered, copied,re-used or redistributed without prior consent from LWES.